Credits

• "Let's Go Digital" Font
http://www.fontspace.com/category/digital%20clock

• KG Fonts
http://www.kimberlygeswein.com/

• "AP Print" Font
http://www.teacherspayteachers.com/Store/Amanda-Pauley

• "Bubbles and Dots" Cover Frame
http://www.teacherspayteachers.com/Store/Katie-Dang

• U.S. Coins Clip Art
www.teacherspayteachers.com/Store/A-Sketchy-Guy

• 3-D Shapes
http://teacherspayteachers.com/Store/Marchena35

• Peanut Butter and Jelly Sandwich Clip Art
https://www.teacherspayteachers.com/Store/Dynelle-Dunn

• Miscellaneous Clip Art
www.clker.com
www.mycutegraphics.com

Created by Ms. Mai Huynh

www.msmaihuynh.com

© 2016 Ms. Mai Huynh. All rights reserved. Purchase of this unit entitles the purchaser the right to reproduce the pages for a single classroom and for educational purposes only. Duplication for more than one classroom, an entire school, an entire school system, or commercial purposes is strictly forbidden without written permission from the publisher. Ms. Mai Huynh: msmaihuynh@gmail.com.

Copying **any** part of this product and placing it on the Internet in any form (even a personal/classroom website) is strictly forbidden and is a violation of the Digital Millennium Copyright Act (DMCA).

SUMMER PACKET

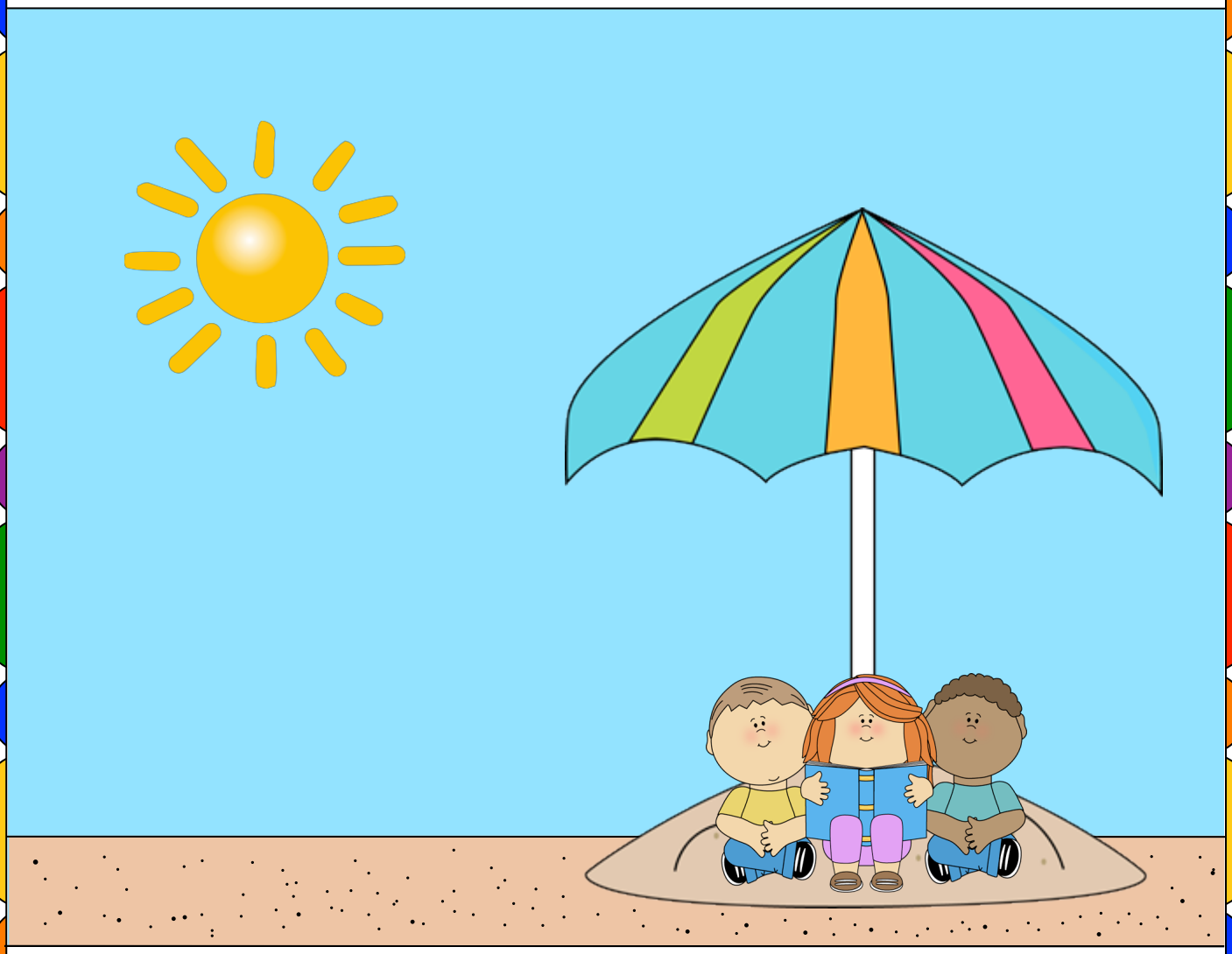

Name: _____

© 2016 Ms. Mai Huynh – www.msmaihuynh.com

SUMMER PACKET

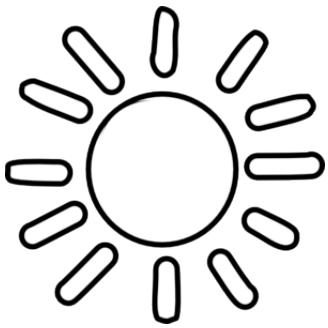

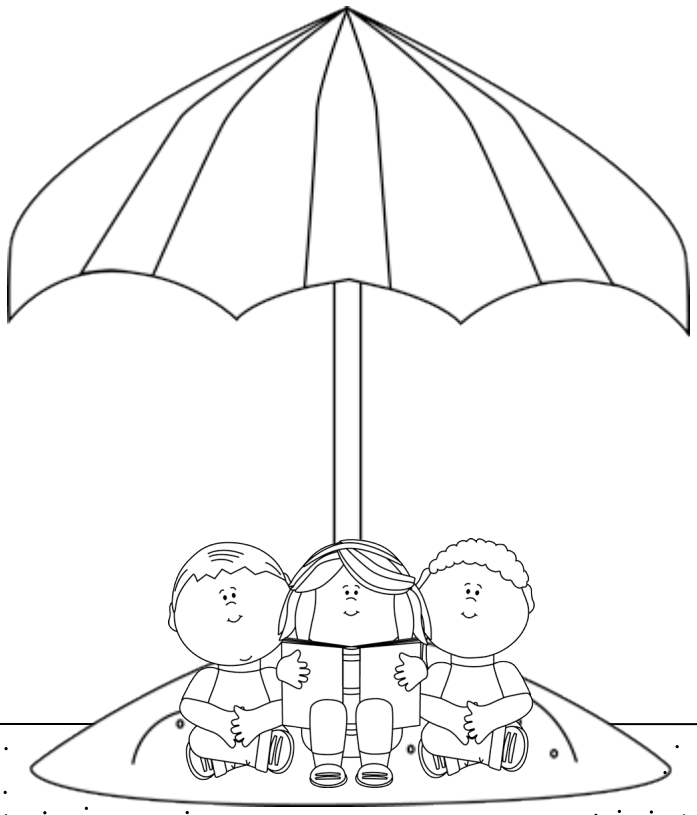

Name: _____

© 2016 Ms. Mai Huynh – www.msmaihuynh.com

Day 1

Score: ____/10 =____% **Name:** _____

1 Mark the word that has the same vowel sound as *hound*.

Ⓐ brown Ⓑ would Ⓒ boat

2 Mark the word that has the same beginning sound as *chest*.

Ⓐ crest Ⓑ chase Ⓒ ship

3 Mark the word that has the same ending sound as *bend*.

Ⓐ ant Ⓑ ten Ⓒ find

4 Mark the sight word that completes the sentence.

Abdul went home ___ he was sick.

Ⓐ always Ⓑ why Ⓒ because

5

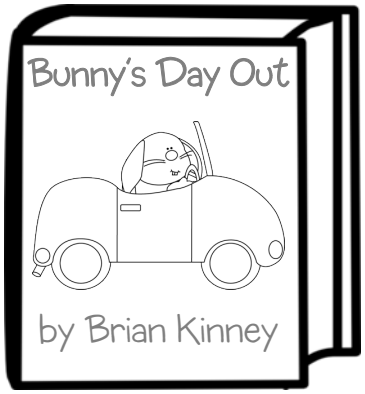

Title: _____

Author: _____

6 What is the value of the underlined digit?

<u>9</u>1

Ⓐ 9

Ⓑ 90

7

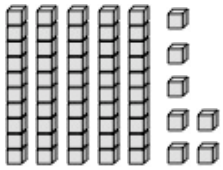

Write the number of blocks as tens and ones.

_____ tens

_____ ones

8

42	78	26
+ 27	− 35	+ 12
____	____	____

9

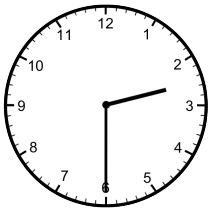

Write the time.

_____

10 Diego buys 13 stamps. He uses 4 of the stamps. How many stamps does he have left?

Answer: _____

© 2016 Ms. Mai Huynh – www.msmaihuynh.com

Day 2 **Score:** ____/10 =____% **Name:** _____

1 Mark the word that rhymes with *bear*.

Ⓐ near Ⓑ here Ⓒ chair

2 Mark the word that rhymes with *rink*.

Ⓐ pink Ⓑ bring Ⓒ trick

3 Mark the word that rhymes with *flag*.

Ⓐ laugh Ⓑ bag Ⓒ have

Look at each pair of homophones. Draw a line from each picture to its matching word.

4

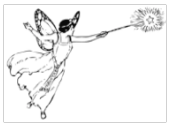

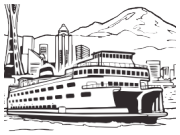

• ferry

• fairy

5

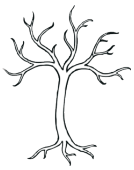

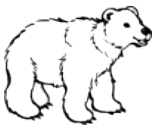

• bare

• bear

6 Find the pattern. Write the missing numbers.

60, 70, _____, 90, 100, _____, 120

7

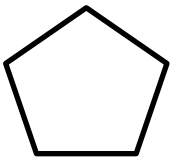

What is the name of the shape?

Ⓐ triangle

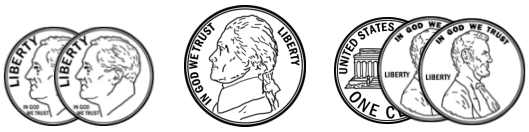

Ⓑ pentagon
Ⓒ hexagon

8

20	50	80
− 10	+ 40	− 60
_____	_____	_____

9 Write how much money in all.

_____

10 Use >, <, or, = to fill in each circle.

77 ◯ 87	56 ◯ 49
43 ◯ 34	31 ◯ 31

© 2016 Ms. Mai Huynh – www.msmaihuynh.com

Day 3 **Score:** ____/10 =____% **Name:** _____

1 Circle the base word in each word.

powerful retake cloudy

2 Circle the suffix in each word.

joyful planted listener

3 Circle the prefix in each word.

dislike unkind unable

Read the first sentence. Then write the underlined verb in past tense to complete the second sentence.

4 **Ashley and Noel walk through the library.**

Ashley and Noel _____ through the library.

5 **My dad grills hamburgers.**

My dad _____ hamburgers.

6 Write the missing number in each box.

14 − ☐ = 6 11 − ☐ = 7

7 Chang buys a book for $3 and a toy car for $4.

How much did he spend? _____

If he paid with $20, how much change will he get back? _____

8 17 − 8 = _____ 6 + 5 = _____

9 Write the numbers in order from least to greatest.

87 78 64 90

_____ _____ _____ _____

10

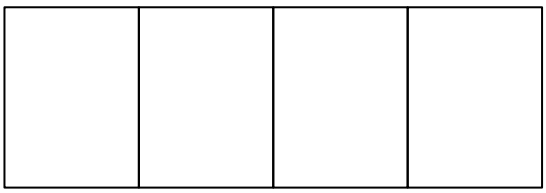

Shade $\frac{3}{4}$ of the rectangle.

© 2016 Ms. Mai Huynh – www.msmaihuynh.com

Day 4 **Score:** ____/10 =____% **Name:** _____

1 Draw a line to match the two words to its contraction.

do not •	• she'll
we are •	• don't
she will •	• we're

2 Write the contraction on the line for each set of words.

I am = _____

we have = _____

4 Complete the sentence by marking the word that is spelled correctly.

We ___ try our best.

Ⓐ allways Ⓑ always Ⓒ alway

5 Write the plural form of the given word.

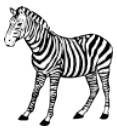

zebra

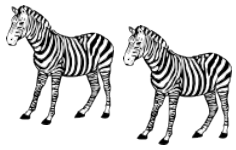

_____

3 Rewrite the sentence with correct capitalization, spelling, and punctuation.

my aunt is visiting for thanksgiving

_____

6

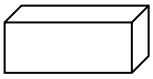

Write the number of vertices of a rectangular prism.

_____ vertices

7

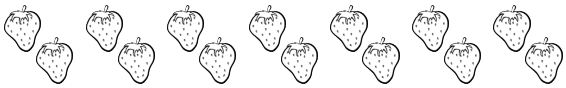

Skip count to write the total number of strawberries.

_____ strawberries

8

20	10
30	43
+ 10	+ 32
____	____

9

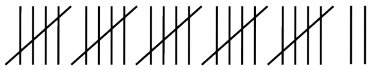

Caillou draws one tally mark for each rabbit he sees at the park. Look at his tally marks. Write the number of rabbits he sees.

_____ rabbits

10

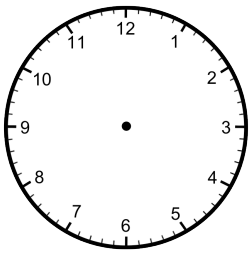

Draw clock hands to show 11:45.

© 2016 Ms. Mai Huynh – www.msmaihuynh.com

Day 5 Score: ____/10 =____% Name: _____

The Greedy Dog

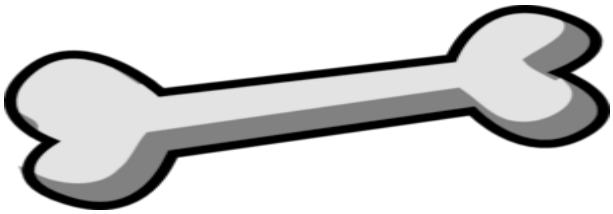

One day, Dog walked through the woods to look for food. It must have been his lucky day because he found a big bone. Dog quickly grabbed it and said to himself, "I'm going to have the best dinner all to myself!"

Dog raced through the woods back towards his house. On his way, Little Dog stopped him to see if she could have a bite of his bone. Dog replied, "No way! I'm very hungry and need to eat this bone all by myself!" Little Dog walked away slowly with her head down.

Dog ran past many trees and jumped over several rocks. Soon Dog came to a bridge that crossed over a calm river. He stood on the bridge and looked down into the water. There he saw a dog with an even larger bone! He thought, "Now I'll have *two* bones for dinner!"

He tried to get the bone he saw in the water. When he opened his mouth to grab it, Dog's bone fell into the water. He watched his bone go down the river. Now Dog was all wet and had nothing to eat for dinner.

© 2016 Ms. Mai Huynh – www.msmaihuynh.com

Day 5 **Score:** ____/10 =____% **Name:** _____

Read *The Greedy Dog*. Then mark the best answer for each question.

1 What is the setting of the story?

Ⓐ at the park

Ⓑ in the woods

Ⓒ in dog's house

2 Who is the main character in the story?

Ⓐ bone

Ⓑ Little Dog

Ⓒ Dog

3 Why won't Dog share his bone with Little Dog?

Ⓐ He wants the bone all to himself.

Ⓑ Little Dog is mean to him.

Ⓒ He doesn't have time to stop.

4 How does Dog lose his dinner?

Ⓐ He hurt his paw.

Ⓑ He drops his bone in the river.

Ⓒ He doesn't have any friends.

5 What does Dog see that causes him to lose his dinner? Write your answer using complete sentences.

_____

_____

_____

_____

_____

_____

6 Melanie finds 1 dime, 3 nickels and 1 penny under the couch cushions. How much money does she find in all?

Answer: _____

7 10 more than 37 is _____.

10 less than 37 is _____.

8 15 − 7 = _____ 10 + 9 = _____

12 − 9 = _____ 8 + 6 = _____

Use the picture graph to answer #9 and #10.

Favorite Ice Cream Flavor

Vanilla	☺ ☺ ☺ ☺ ☺ ☺
Chocolate	☺ ☺ ☺
Strawberry	☺ ☺ ☺ ☺

☺ **= 2 children**

9 How many children chose strawberry?

_____

10 How many more children chose vanilla than chocolate?

_____

© 2016 Ms. Mai Huynh – www.msmaihuynh.com

ANSWER KEY

Day 1 Score: Answer Key Name: _____

1. Mark the word that has the same vowel sound as *hound*.
   (A) brown (B) would (C) boat
2. Mark the word that has the same beginning sound as *chest*.
   (A) crest (B) chase (C) ship
3. Mark the word that has the same ending sound as *bend*.
   (A) ant (B) ten (C) find
4. Mark the sight word that completes the sentence.
   Abdul went home ___ he was sick.
   (A) always (B) why (C) because
5. 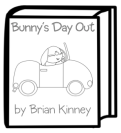

   Title: Bunny's Day Out
   Author: Brian Kinney
6. What is the value of the underlined digit?
   91 (A) 9 (B) 90
7.

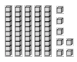

Write the number of blocks as tens and ones.

   5 tens
   7 ones
8. 42 + 27 = 69; 78 − 35 = 43; 26 + 12 = 38
9.

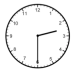

Write the time.

   2:30
10. Diego buys 13 stamps. He uses 4 of the stamps. How many stamps does he have left?
    Answer: 9 stamps

© 2016 Ms. Mai Huynh – www.msmaihuynh.com

Day 2 Score: Answer Key Name: _____

1. Mark the word that rhymes with *bear*.
   (A) near (B) here (C) chair
2. Mark the word that rhymes with *rink*.
   (A) pink (B) bring (C) trick
3. Mark the word that rhymes with *flag*.
   (A) laugh (B) bag (C) have
4.

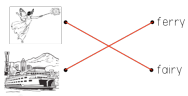

Look at each pair of homophones. Draw a line from each picture to its matching word.

   ferry
   fairy
5. 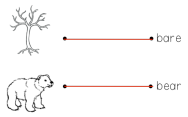
   bare
   bear
6. Find the pattern. Write the missing numbers.
   60, 70, 80, 90, 100, 110, 120
7.

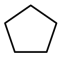

What is the name of the shape?

   (A) triangle (B) pentagon (C) hexagon
8. 20 − 10 = 10; 50 + 40 = 90; 80 − 60 = 20
9.

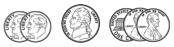

Write how much money in all.

   28¢
10. Use >, <, or, = to fill in each circle.
    77 < 87; 56 > 49; 43 > 34; 31 = 31

© 2016 Ms. Mai Huynh – www.msmaihuynh.com

Day 3 Score: Answer Key Name: _____

1. Circle the base word in each word.
   (powerful) (retake) (cloudy)
2. Circle the suffix in each word.
   (joyful) (planted) (listener)
3. Circle the prefix in each word.
   (dislike) (unkind) (unable)
4. Read the first sentence. Then write the underlined verb in past tense to complete the second sentence.
   Ashley and Noel walk through the library.
   Ashley and Noel walked **through the library.**
5. **My dad grills hamburgers.**
   My dad grilled **hamburgers.**
6. Write the missing number in each box.
   14 − 8 = 6; 11 − 4 = 7
7. Chang buys a book for $3 and a toy car for $4.
   How much did he spend? $7.00
   If he paid with $20, how much change will he get back? $13.00
8. 17 − 8 = 9; 6 + 5 = 11
9. Write the numbers in order from least to greatest.
   87 78 64 90
   64 78 87 90
10.

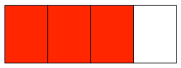

Shade $\frac{3}{4}$ of the rectangle.

© 2016 Ms. Mai Huynh – www.msmaihuynh.com

Day 4 Score: Answer Key Name: _____

1. Draw a line to match the two words to its contraction.
   do not • • she'll
   we are • • don't
   she will • • we're
2. Write the contraction on the line for each set of words.
   I am = I'm
   we have = we've
3. Rewrite the sentence with correct capitalization, spelling, and punctuation.
   my aunt is visiting for thanksgiving
   My aunt is visiting for Thanksgiving.
4. Complete the sentence by marking the word that is spelled correctly.
   We ___ try our best.
   (A) allways (B) always (C) alway
5.

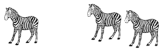

Write the plural form of the given word.

   zebra — zebras
6.

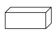

Write the number of vertices of a rectangular prism.

   8 vertices
7.

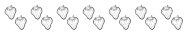

Skip count to write the total number of strawberries.

   14 strawberries
8. 20 + 30 + 10 = 60; 10 + 43 + 32 = 85
9.

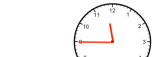

Caillou draws one tally mark for each rabbit he sees at the park. Look at his tally marks. Write the number of rabbits he sees.

   27 rabbits
10. Draw clock hands to show 11:45.

© 2016 Ms. Mai Huynh – www.msmaihuynh.com

Day 5 Score: Answer Key Name: _____

Read *The Greedy Dog*. Then mark the best answer for each question.

1. What is the setting of the story?
   (A) at the park (B) in the woods (C) in dog's house
2. Who is the main character in the story?
   (A) bone (B) Little Dog (C) Dog
3. Why won't Dog share his bone with Little Dog?
   (A) He wants the bone all to himself.
   (B) Little Dog is mean to him.
   (C) He doesn't have time to stop.
4. How does Dog lose his dinner?
   (A) He hurt his paw.
   (B) He drops his bone in the river.
   (C) He doesn't have any friends.
5. What does Dog see that causes him to lose his dinner? Write your answer using complete sentences.
   Answers will vary. Possible response: He thinks he sees a dog with a bigger bone. The dog he thinks he sees is just his own reflection.
6. Melanie finds 1 dime, 3 nickels and 1 penny under the couch cushions. How much money does she find in all?
   Answer: 26¢ or $0.26
7. 10 more than 37 is 47.
   10 less than 37 is 27.
8. 15 − 7 = 8; 10 + 9 = 19; 12 − 9 = 3; 8 + 6 = 14

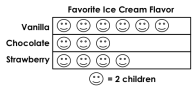

Use the picture graph to answer #9 and #10.

9. How many children chose strawberry?
   8 children
10. How many more children chose vanilla than chocolate?
    6 children

© 2016 Ms. Mai Huynh – www.msmaihuynh.com

© 2016 Ms. Mai Huynh – www.msmaihuynh.com